MATEMATIKA - PONEDJELJAK: 7.3.2022.

ZADATAK: OBOJI SLIČICU KOJA PRIKAZUJE TOČAN BROJ PREDMETA!

1)	4	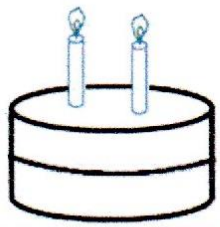	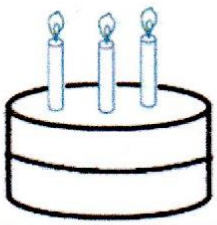	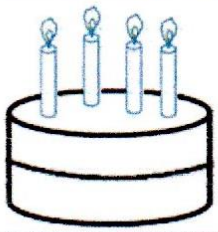
2)	3	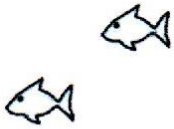	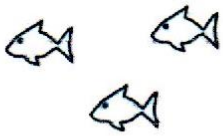	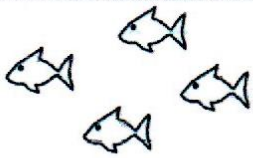
3)	5	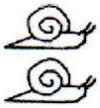	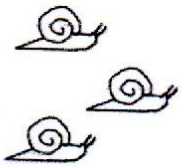	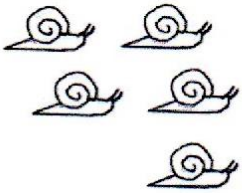
4)	2	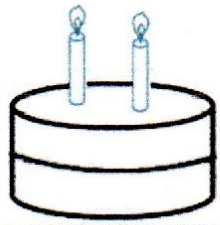	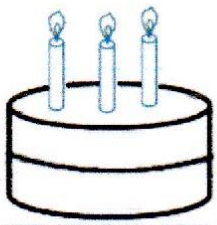	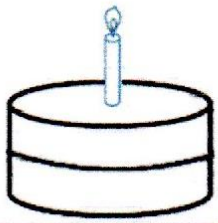
5)	6	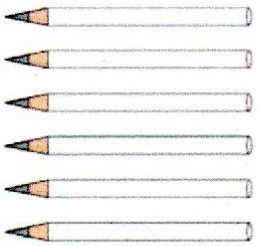	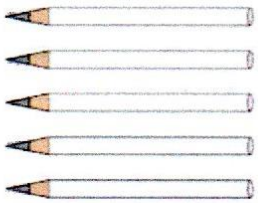	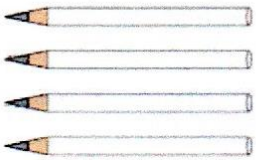