MATEMATIKA - PONEDJELJAK: 21.3.2022.

ZADATAK: USPOREDI I ZAOKRUŽI GDJE IMA VIŠE ŽIVOTINJA!

	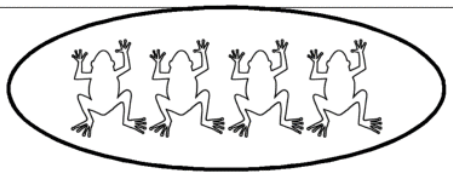	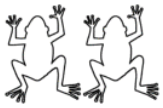
1)	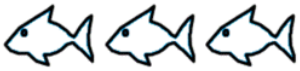	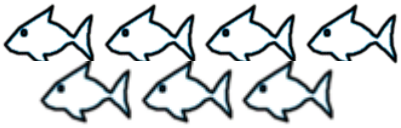
2)	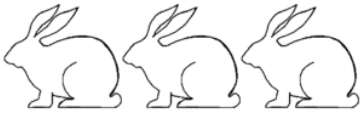	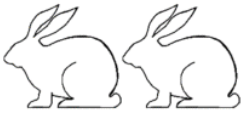
3)	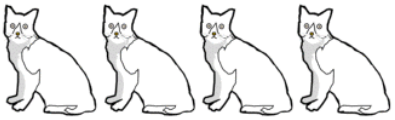	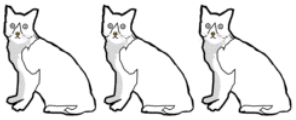
4)	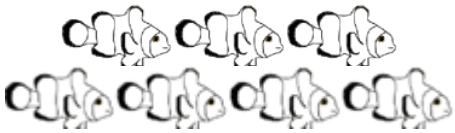	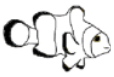
5)	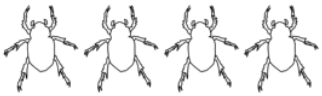	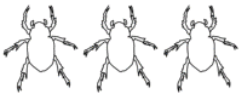