MATEMATIKA – UTORAK : 5.4.2022.

ZADATAK: ZBROJI!

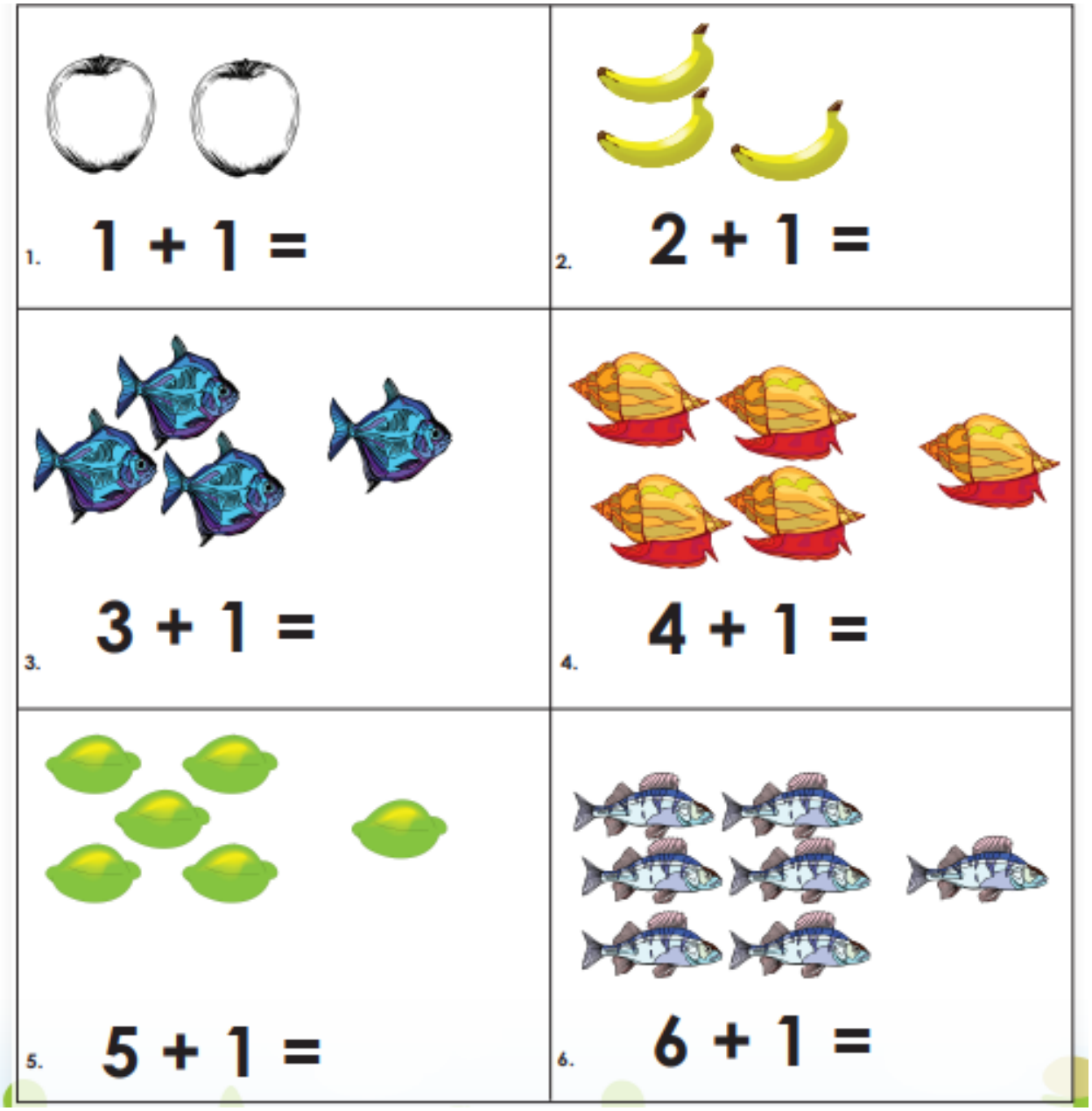