MATEMATIKA – UTORAK: 17.11.2020.

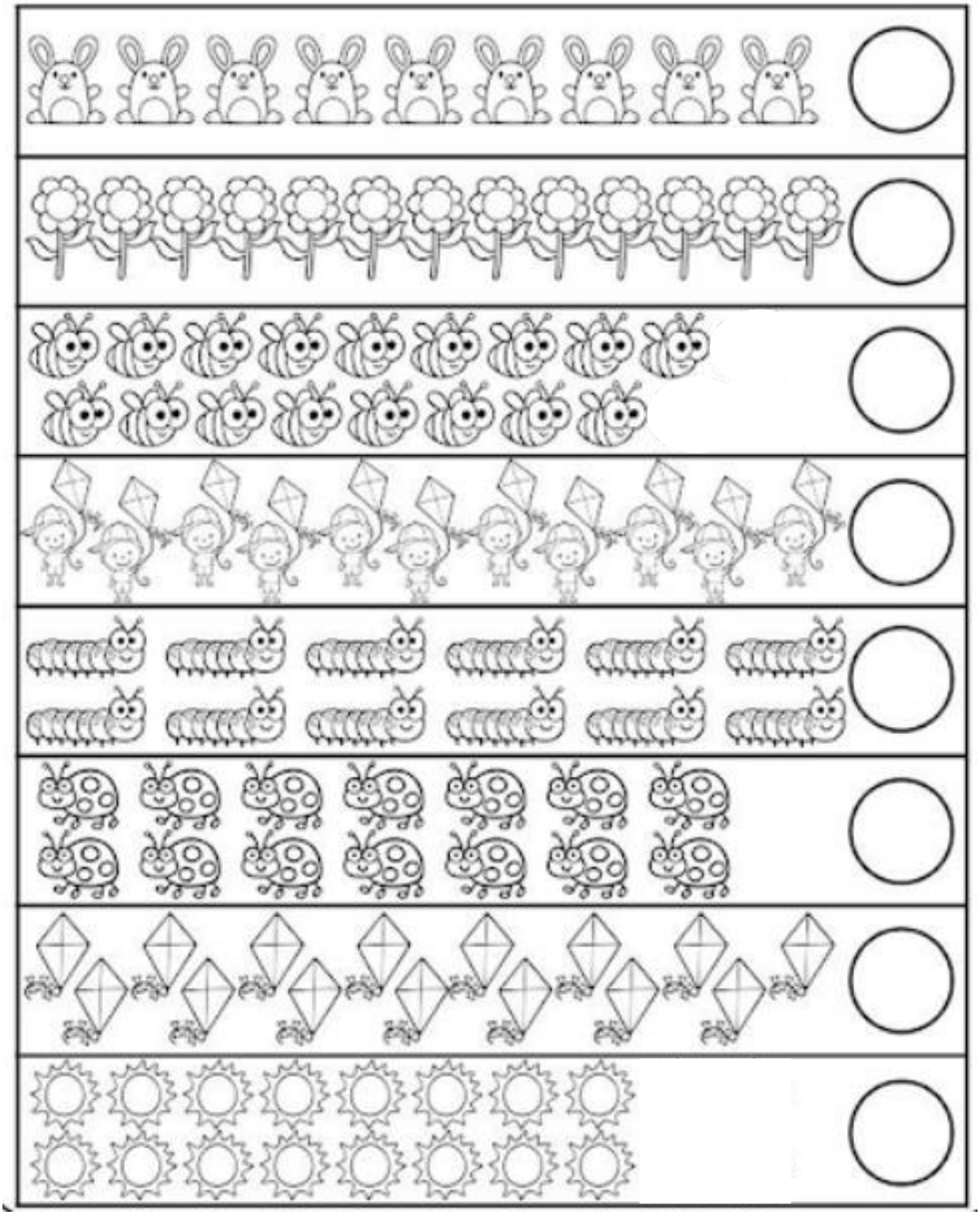

ZADATAK: IZBROJI I NAPIŠI KOLIKO ČEGA IMA. OBOJI CRTEŽE.